Quiz 1 (Monday Afternoon)

Name:

Recitation Instructor

1.

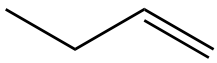

Give the IUPAC name of the following molecule (2 points). _____

2.

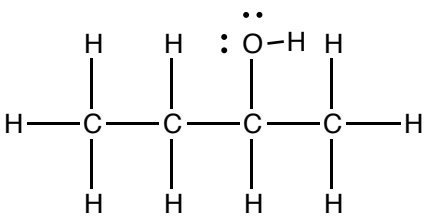

Redraw the following molecule using line-angle notation. (2 points)

3.

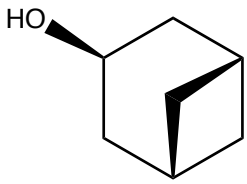

Is the following molecule chiral or achiral. If achiral, is it meso? (3 points)

4.

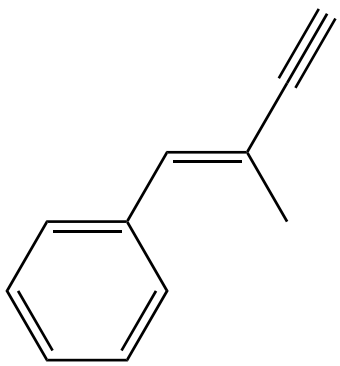

Is the following alkene *E* or *Z*? <u>Show all of your work</u>. (3 points)